TOPIC 15-3: MORE AREA

EXAMPLE 1:

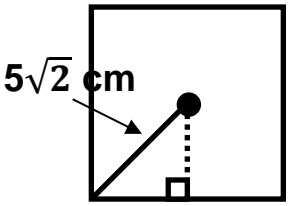

Find the perimeter and area of the square below.

EXAMPLE 2:

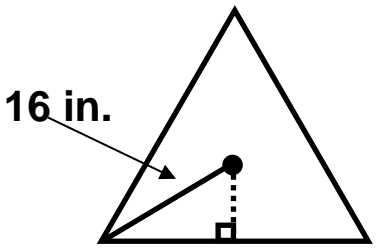

Find the perimeter and area of the equilateral triangle below.

EXAMPLE 3:

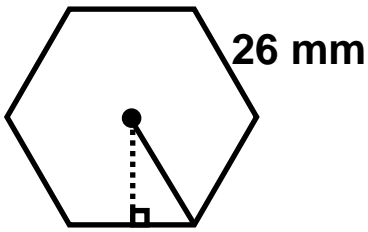

Find the perimeter and area of the regular hexagon below.

EXAMPLE 4:

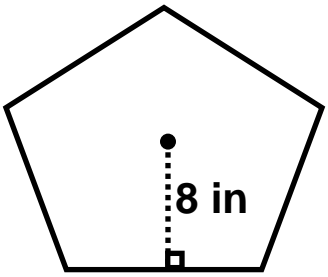

Find the perimeter and area of the regular polygon. Round to the nearest tenth.

EXAMPLE 5:

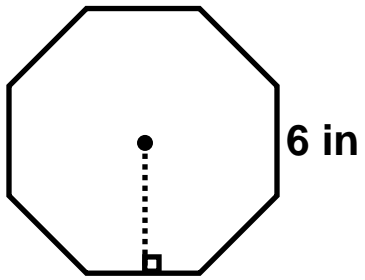

Find the perimeter and area of the regular polygon. Round to the nearest thousandth.

EXAMPLE 6:

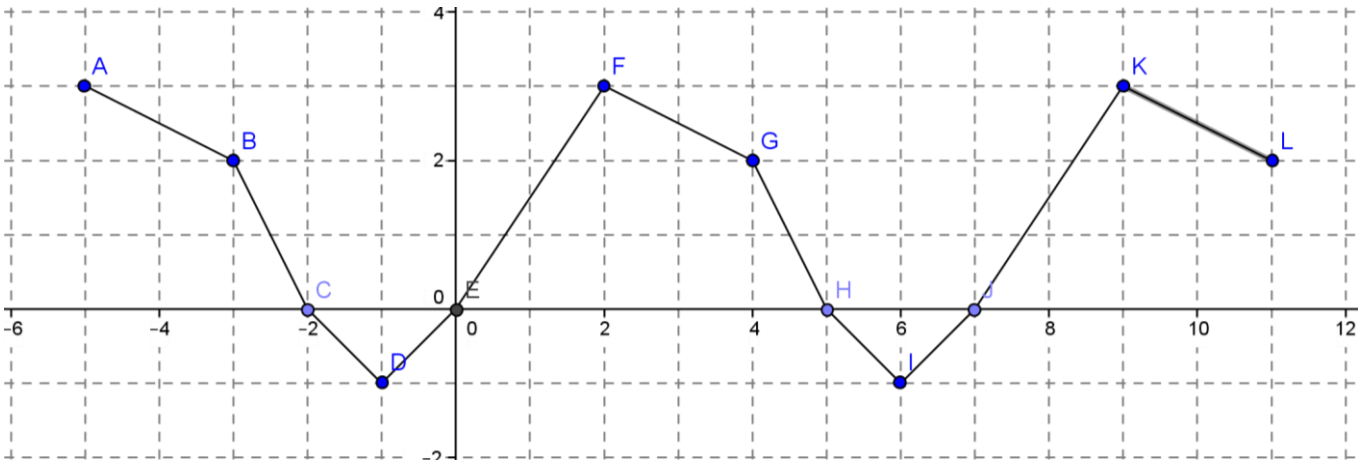

Find the Total Area and Net Area under the curve from $-5 \leq x \leq 11$