NAME_____**DATE**_____**PER.**_____

SPECIAL SEGMENTS IN CIRCLES

Find the value of 'x' in each of the following.

1. x = _____	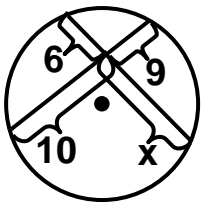
2. x = _____	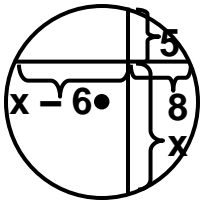
3. x = _____	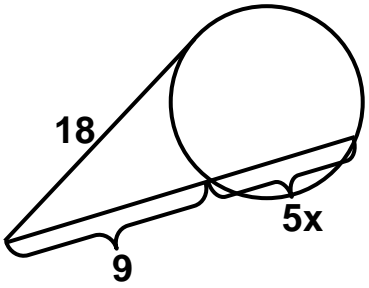
4. x = _____	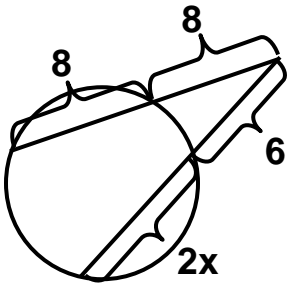
5. x = _____	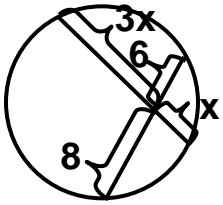
6. x = _____	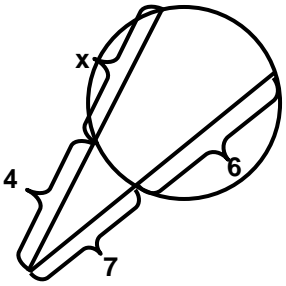

7. x = _____	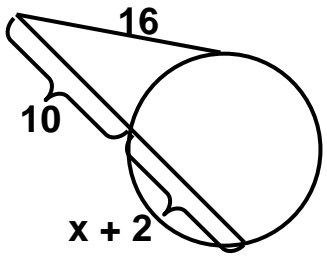
8. x = _____	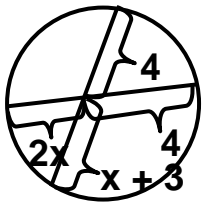
9. x = _____	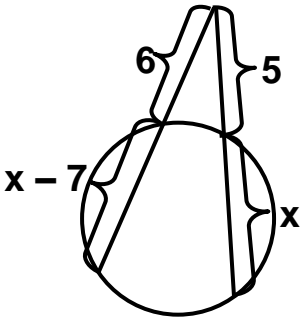
10. x = _____	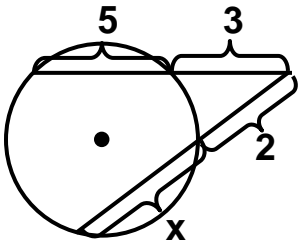
11. x = _____	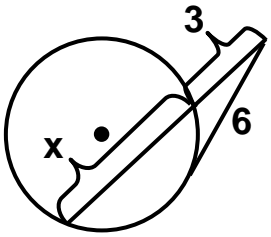

Find the length of the radius.

12. r = _____	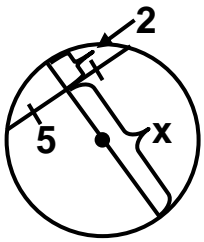

REVIEW PROBLEMS

Find the circumference and area of each circle.

13. C = _____ A = _____	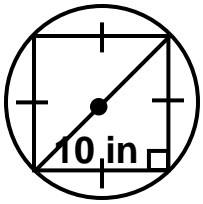
14. C = _____ A = _____	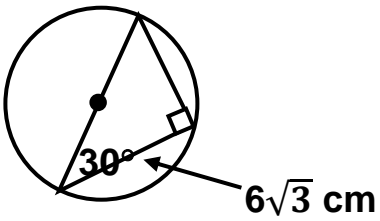

Find the value of 'x'.

15. x = _____	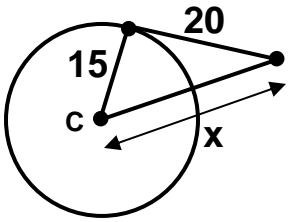
16. x = _____	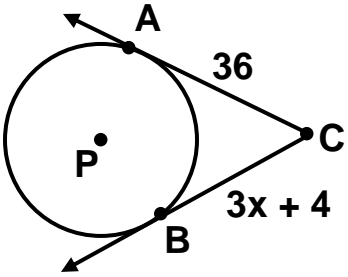